SUMMER PACKET

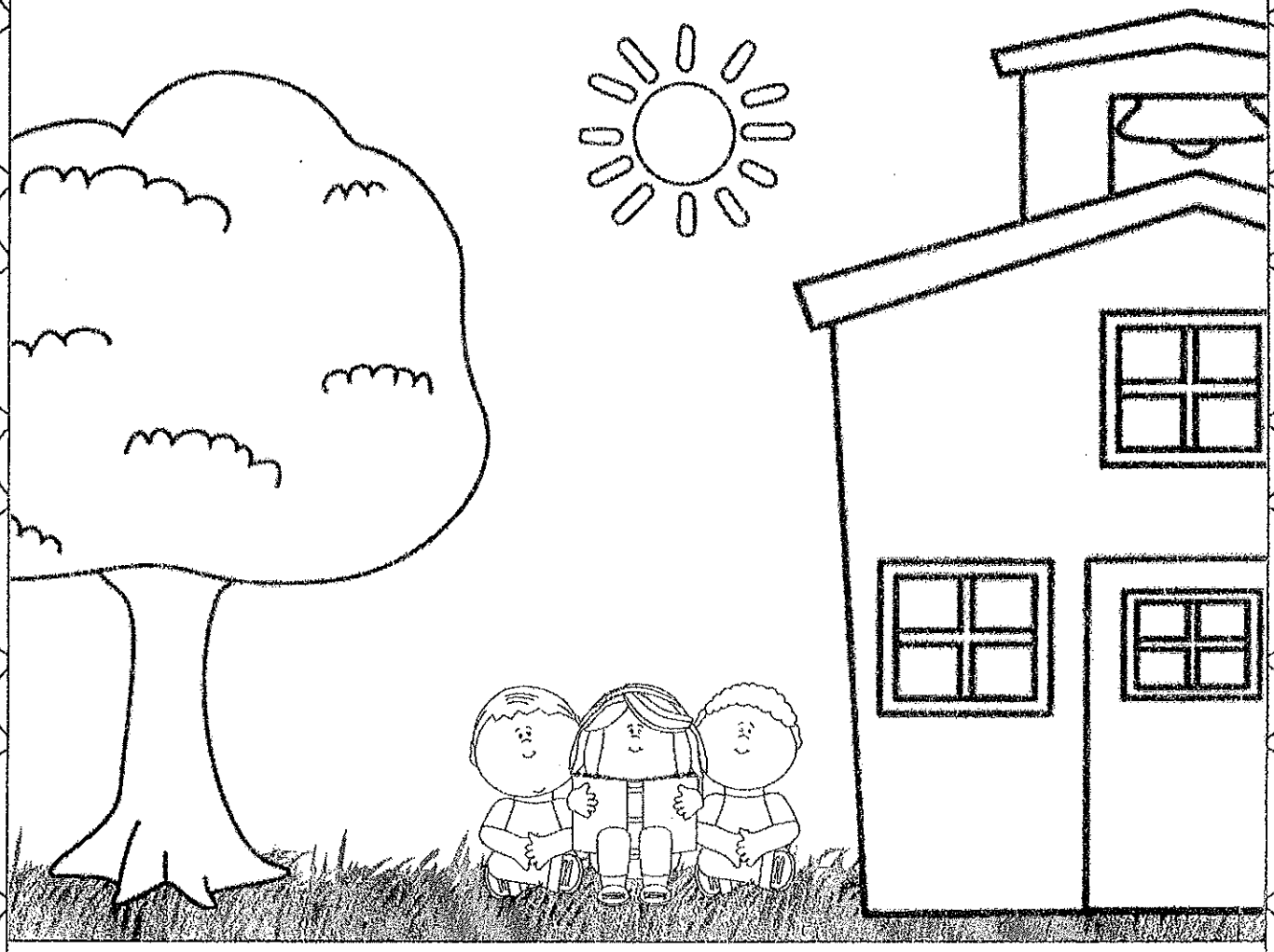

Name: _____

© 2016 Ms. Mai Huynh – www.msmaihuynh.com

Name _____

Missing Numbers

Fill in missing numbers on 100's chart

1	2	3		5	6		8		10
	12		14		16	17		19	
21		23		25			28		30
	32		34		36			39	
41		43	44	45		47	48		50
	52	53		55		57		59	60
61		63	64		66	67	68		
		73		75	76		78		80
81		83	84	85		87		89	
	92		94		96	97	98	99	

Name_____

Summer Pattern Practice

Directions: Cut out the correct picture to complete each pattern.

1.

2.

3.

4.

5.

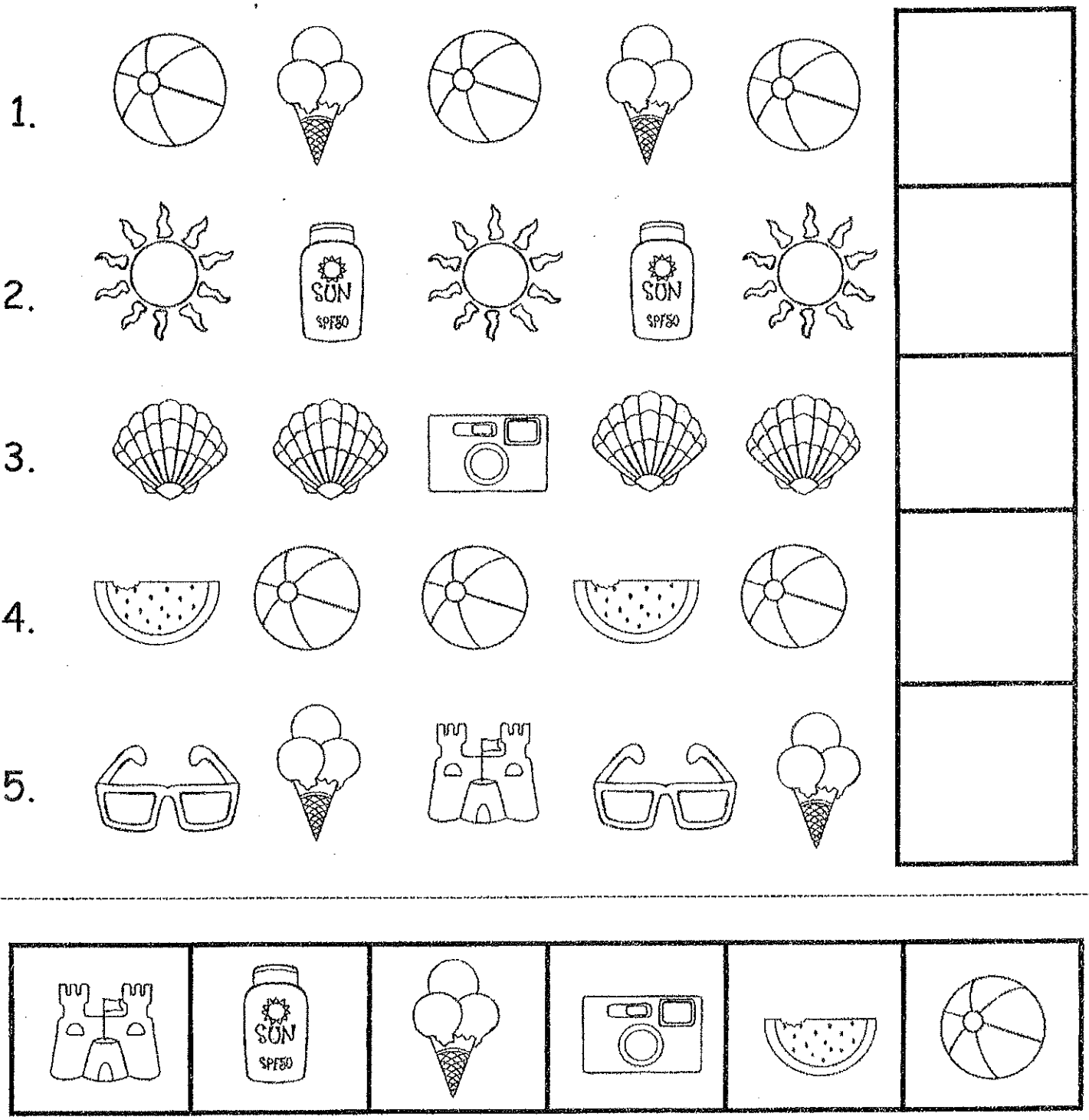

©MrsMcCoyCrew

Name:_____

Comparing Numbers

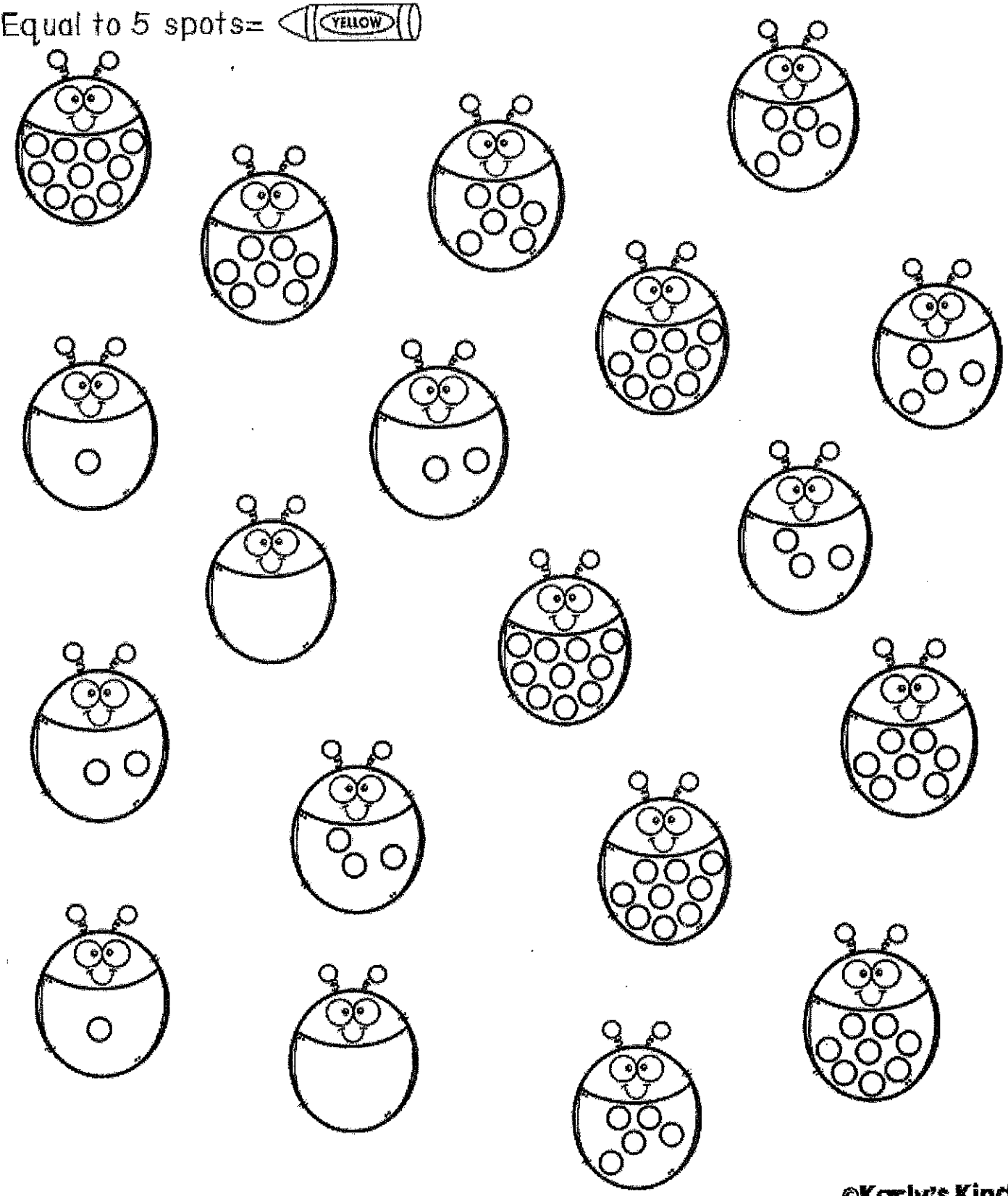

Greater than 5 spots= GREEN Less Than 5 spots= BLUE

Equal to 5 spots= YELLOW

©Karly's Kinders

Name:_____

Find the Missing Number

10	20	30		50
20		40	50	60
	40	50		70
40	50	60		
50	60		80	

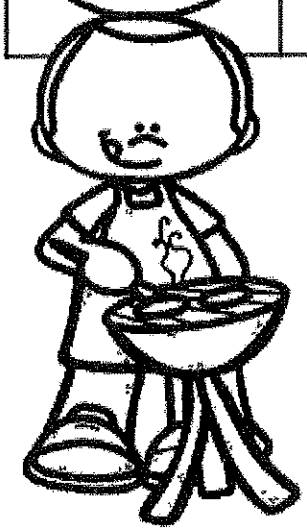

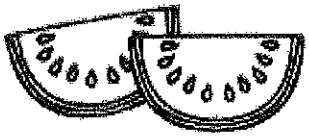

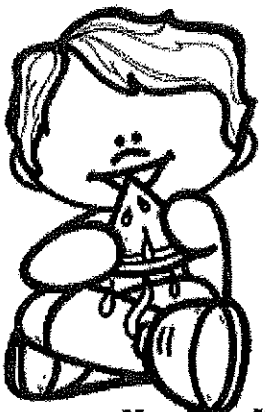

©Karly's Kinders

©The Playbook 2017

ADDITION WITHIN 5

Find the Sum!

0	2	2	0	2
+ 1	+ 3	+ 0	+ 5	+ 2
4	0	1	0	1
+ 1	+ 3	+ 2	+ 2	+ 3

SKIP COUNTING

Skip count by 2s, 5s, and 10s. Fill in the popsicles with the missing numbers.

2s	2	4		8		12			18
5s		10			25	30		40	
10s		20	30			60		80	

©The Playbook 2017

Name:_____

Count & Graph

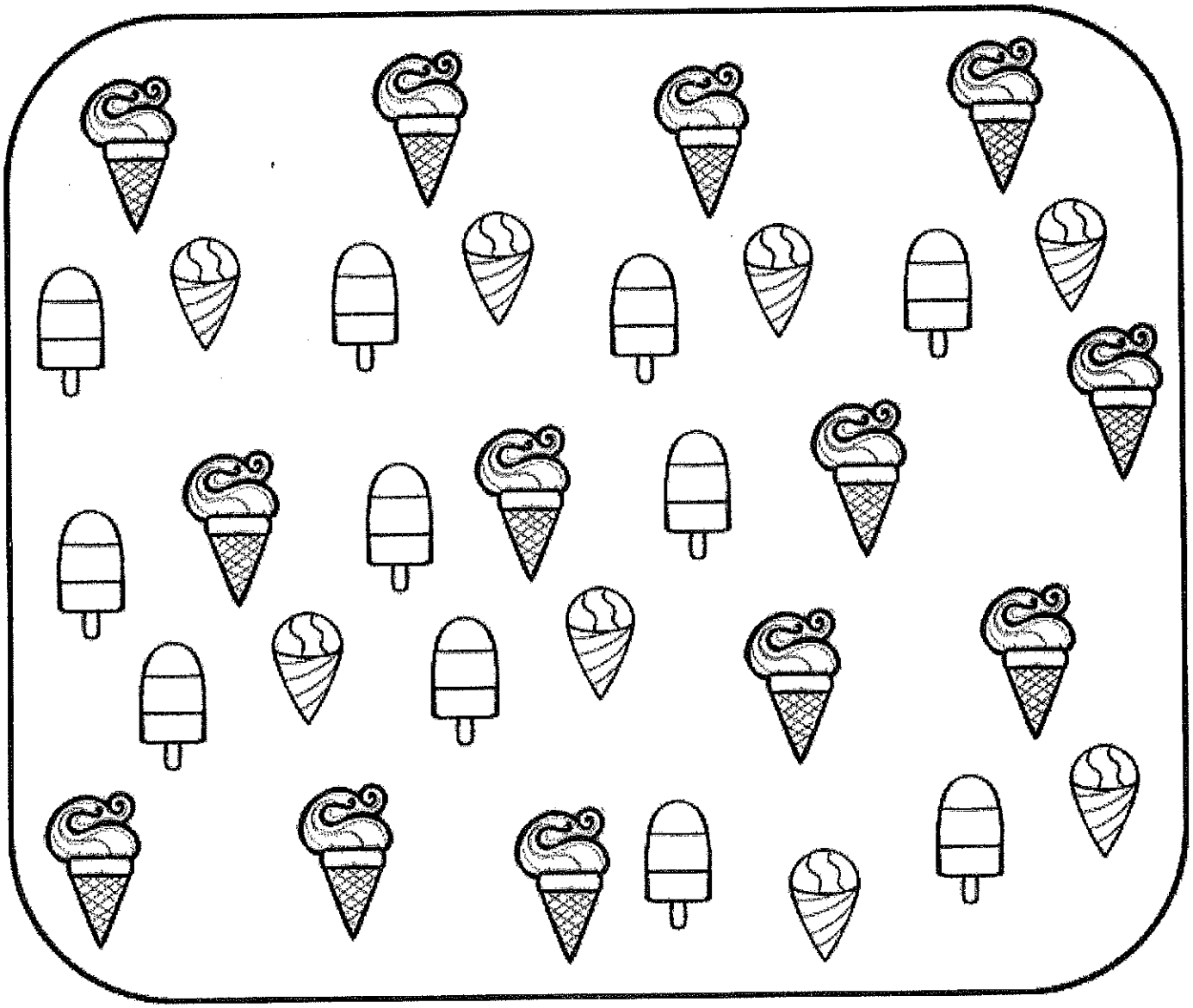

	1	2	3	4	5	6	7	8	9	10	11	12	13	14

©Karly's Kinders

Name: _____

Simple Subtraction

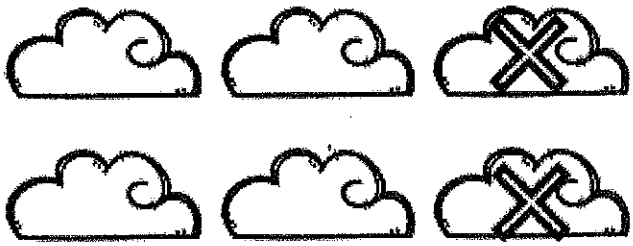

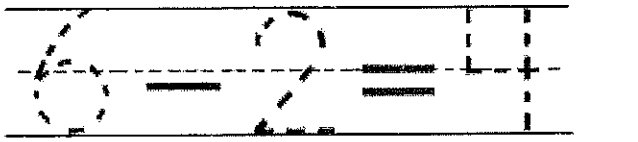

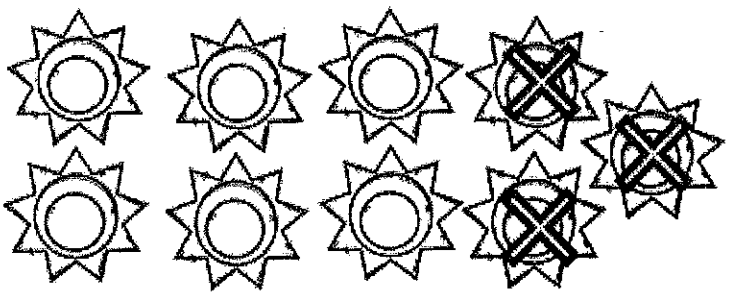

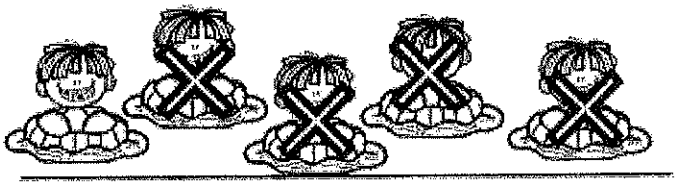

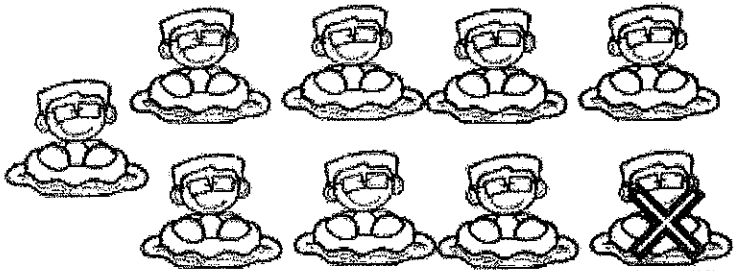

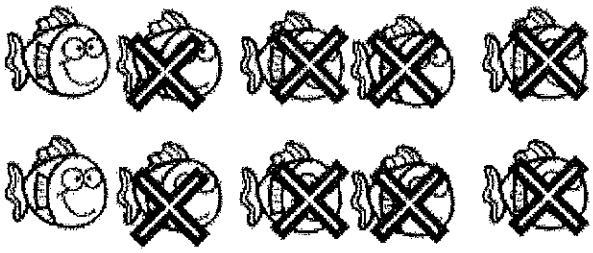

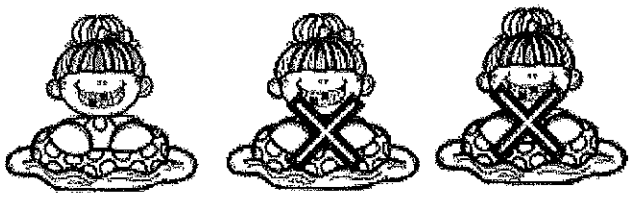

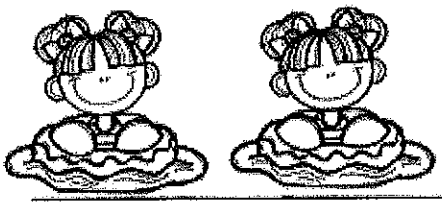

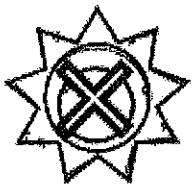

©Karlv's Kinders

Name _____

Color By Coin Picture

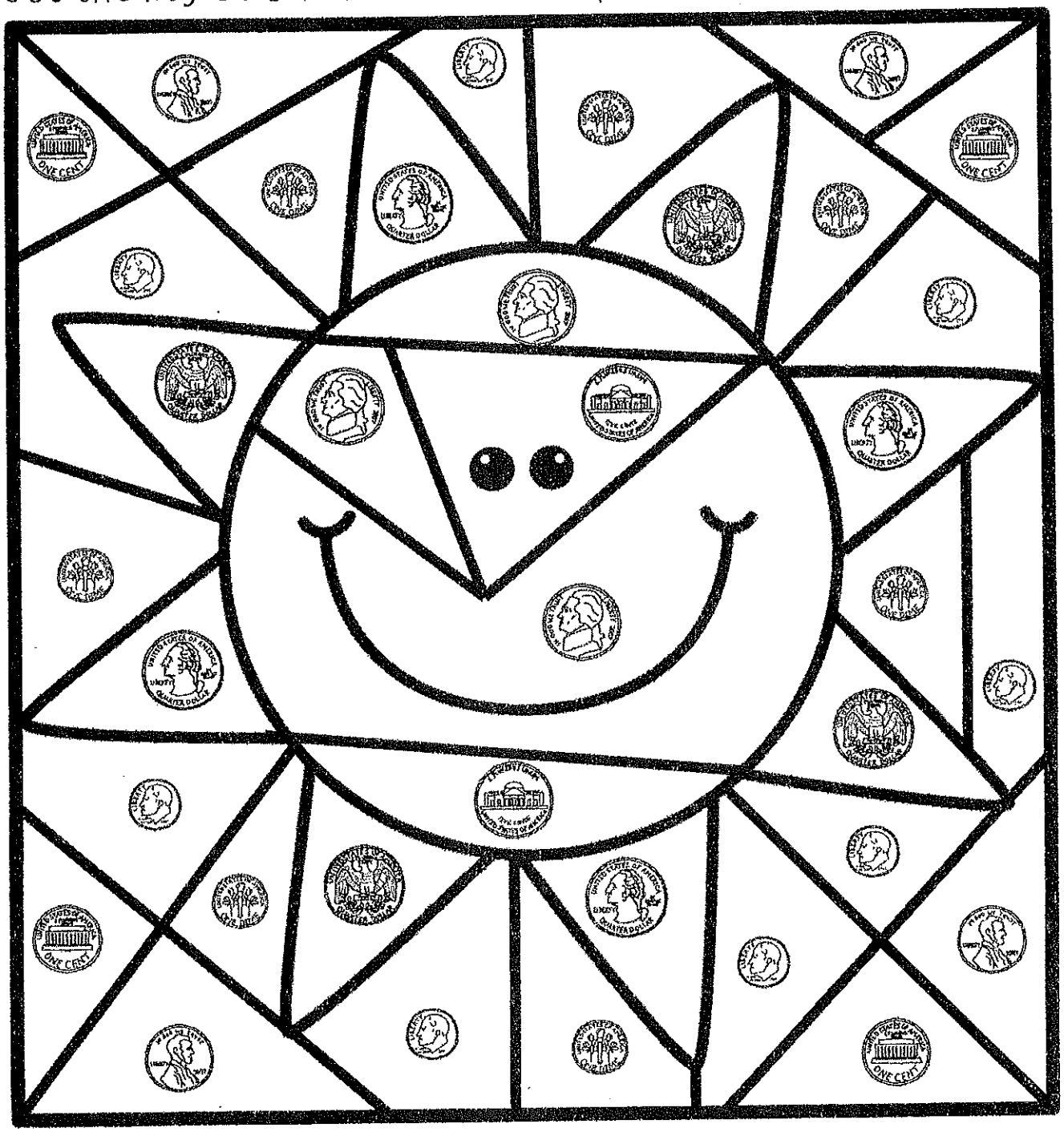

Use the key below to color in the spaces and reveal a picture!

1¢ = blue

5¢ = yellow

10¢ = orange

25¢ = red

© Lauren Thompson @ Mrs. Thompson's Treasures

Directions: Write correct time under each clock

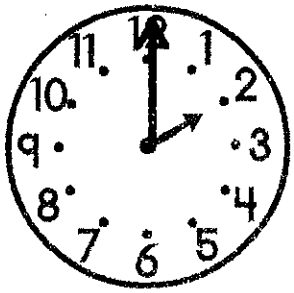	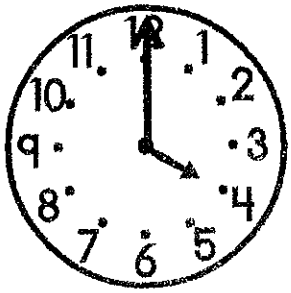	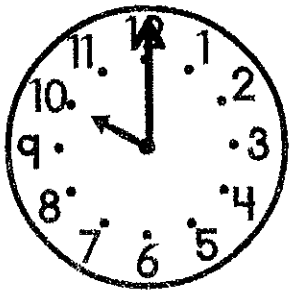
:	:	:
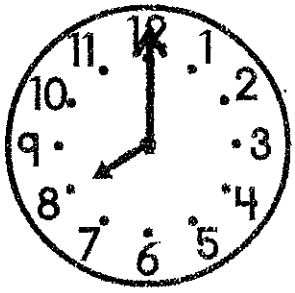	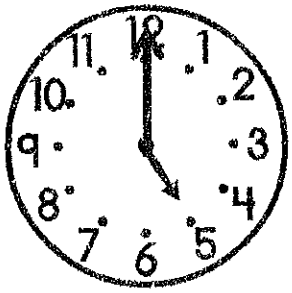	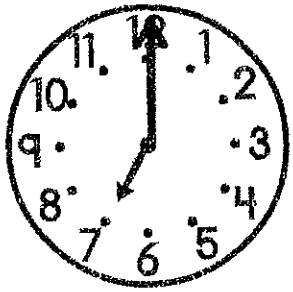
:	:	:
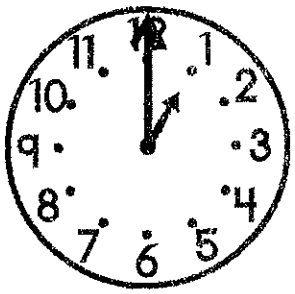	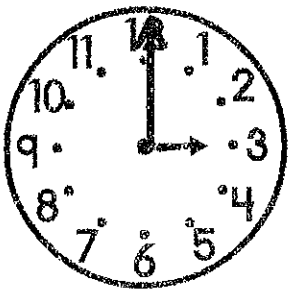	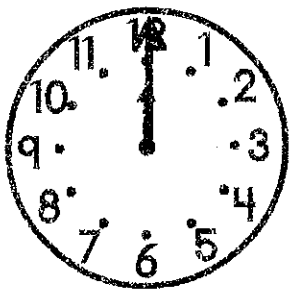
:	:	:
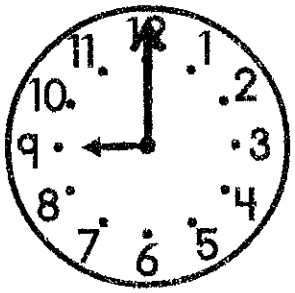	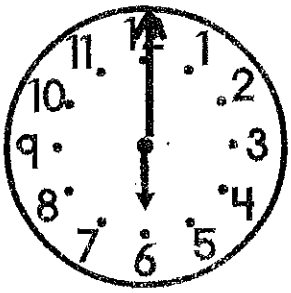	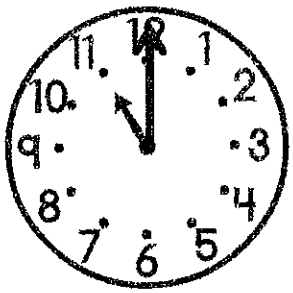
:	:	: